Notes, Rests, Dotted Notes and Ledger Lines

Stems are added to the notes and can be either up or down as well as to the left or right side

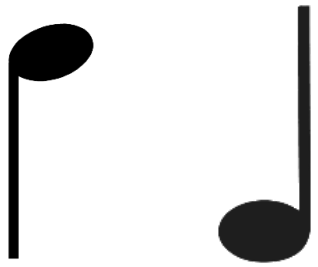

When the stem is pointing down the notehead is to the right

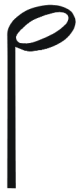

When the stem is pointing up the notehead is to the left

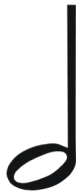

Our staff consists of five lines

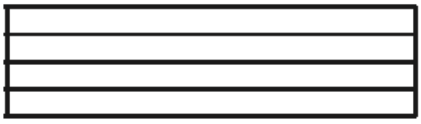

When the note is above the middle line, the stem will go down

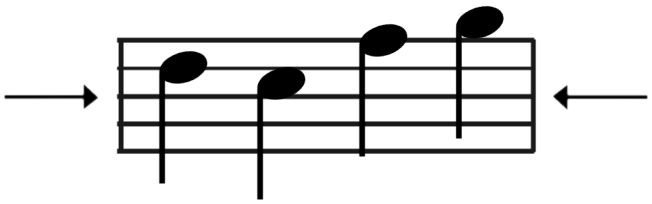

When the note is below the middle line, the stem will go up

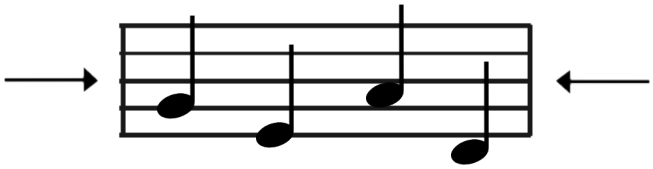

When the note is on the middle it can go either up or down

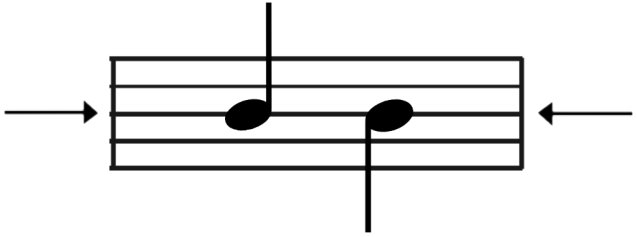

1) Add stems to the following notes

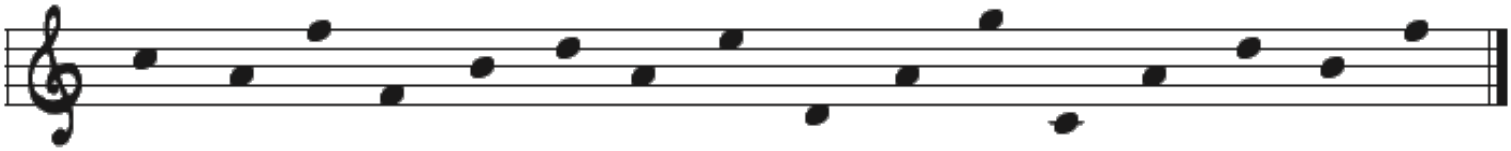

When a flag is added to the note it is always on the right side

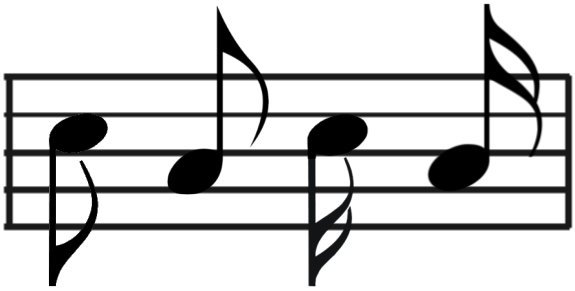

2)

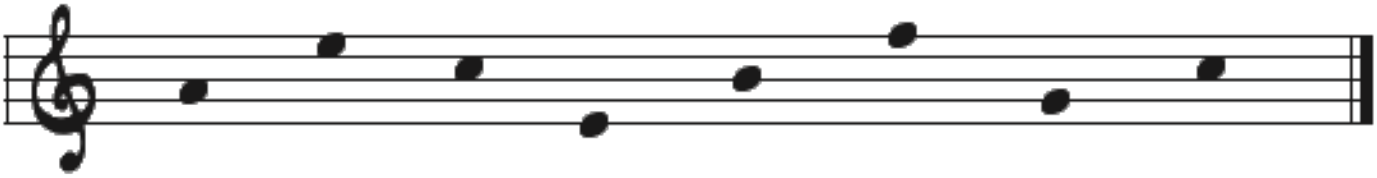

Add stems to all these notes eighth notes

Notes and Equivalent Rests				
Whole Note	𝅝	4 Beats	𝄻	Whole Rest
Half Note	𝅗𝅥	2 Beats	𝄼	Half Rest
Quarter Note	♩	1 Beat	𝄽	Quarter Rest
Eighth Note	♪	1/2 Beat	𝄾	Eighth Rest
Sixteenth Note	𝅘𝅥𝅯	1/4 Beat	𝄿	Sixteenth Rest

Dots affect the overall rhythmic value of the note

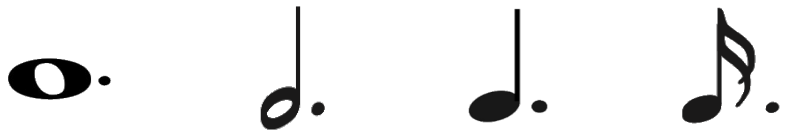

the dot is always on the right side of the note

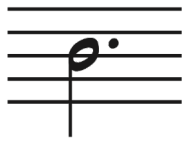

If a note is on the line, we place the dot in the middle
of the space immediately after the note

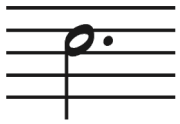

If the note is on the space, we place the dot in the middle
of the space after the note

3)

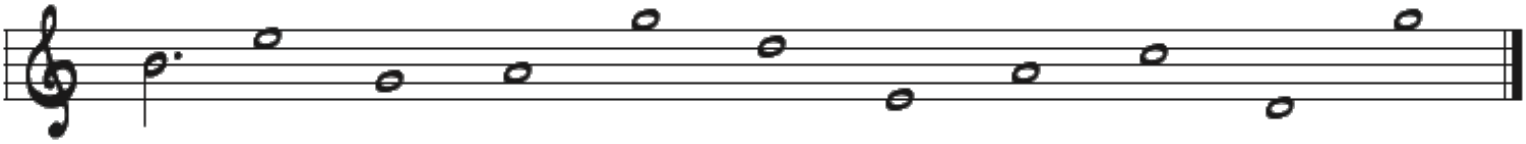

Add stems and dots after each note

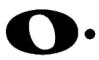

When we have a dot, we take the value of the note
and add half of its value

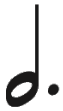

Whole note equals 4 beats
Half of 4 is 2
Dotted whole note equals 6 beats

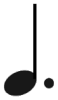

A half note equals 2 beats
Half of 2 is 1
Dotted half note equals 3 beats

A quarter note equals 1 beats
Half of 1 is 1/2
Dotted quarter note equals 1 1/2 beats

List of dotted notes and their values

𝅝.	𝅝 + 𝅗𝅥	6 Beats
𝅗𝅥.	𝅗𝅥 + ♩	3 Beats
♩.	♩ + ♪	1 1/2 Beats
♪.	♪ + 𝅘𝅥𝅯	3/4 Beat
𝅘𝅥𝅯.	𝅘𝅥𝅯 + 𝅘𝅥𝅰	3/8 of a beat

4)

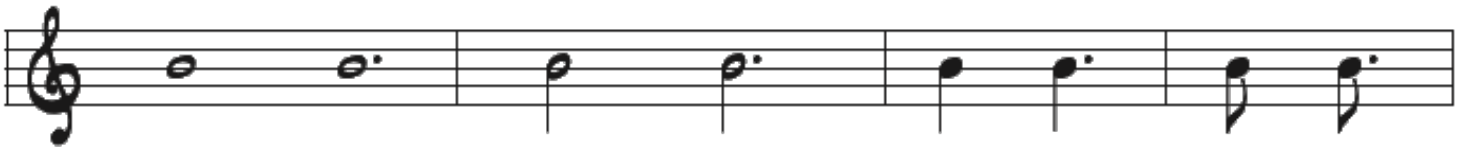

Write how many beats each note gets

5) Name the note or rest and how many beats

𝅗𝅥 =

♩. =

𝄽 =

𝅝. =

𝄾 =

♩ =

𝄼 =

♪. =

𝄿 =

𝅝 =

♪ =

𝅗𝅥. =

𝅘𝅥𝅯 =

𝅘𝅥𝅯. =

-Ledger lines extend the range of the staff

-They must be spaced the same height as the staff lines

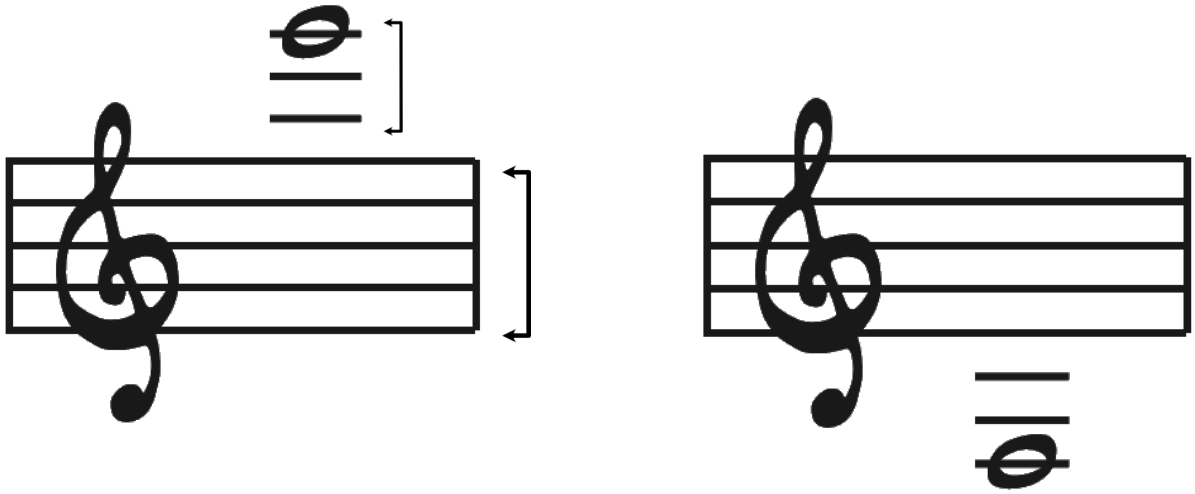

If the note is on a space, we do not place the ledger line on the outside of the note

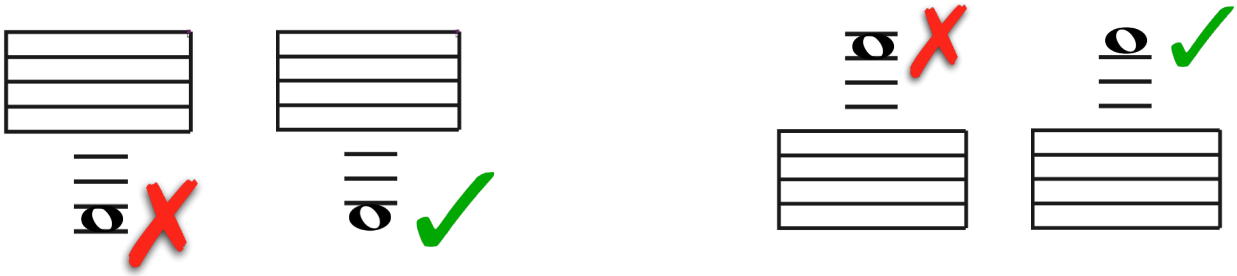

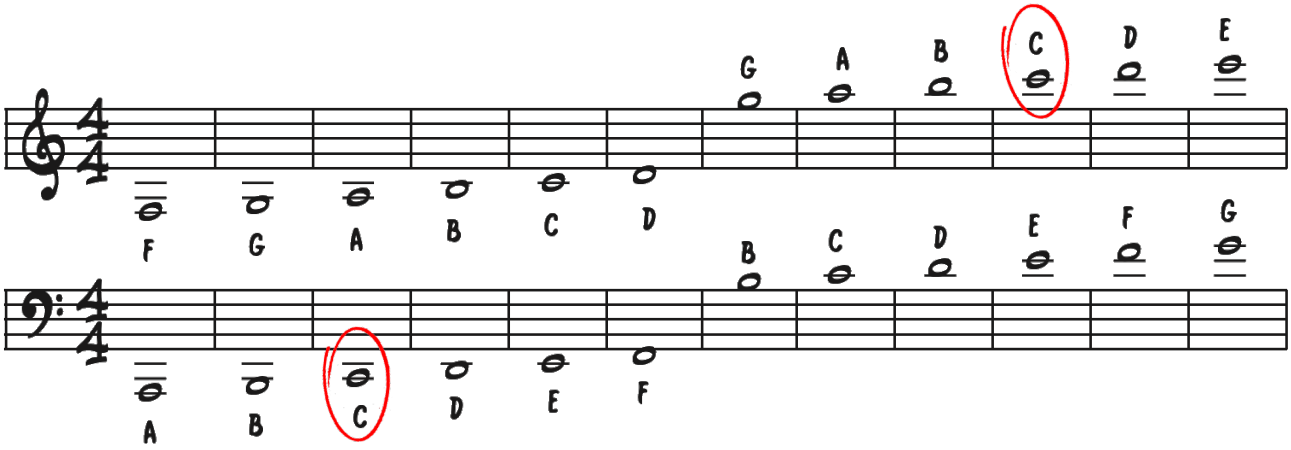

Ledger lined notes in the treble and bass clef.

Two ledger lines above the treble clef is C

Two ledger lines below the bass clef is C

6)

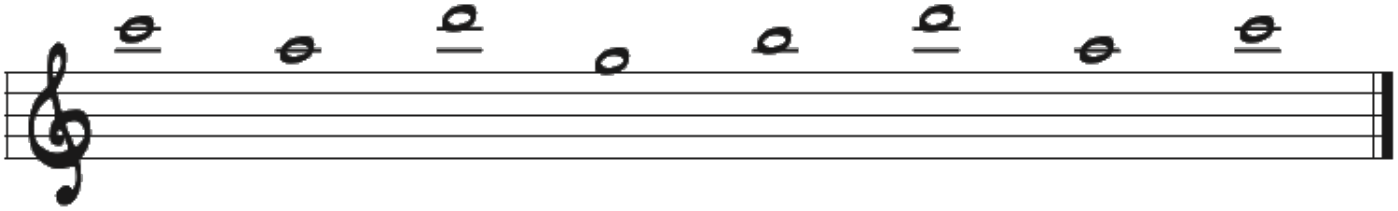

Name The notes above the staff in the treble clef

7)

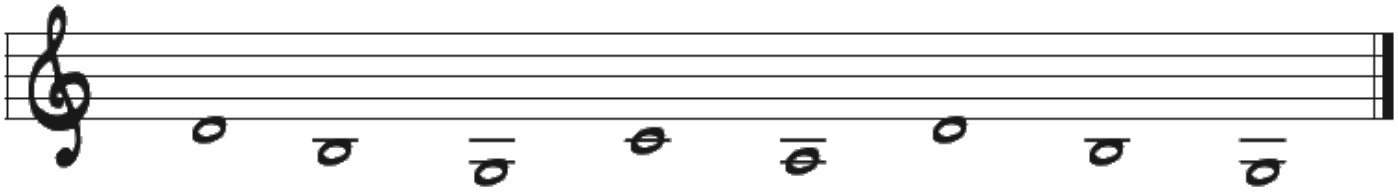

Name The notes below the staff in the treble clef

8)

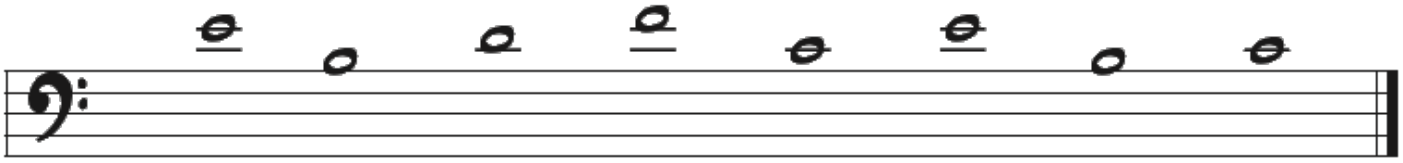

Name The notes above the staff in the bass clef

9)

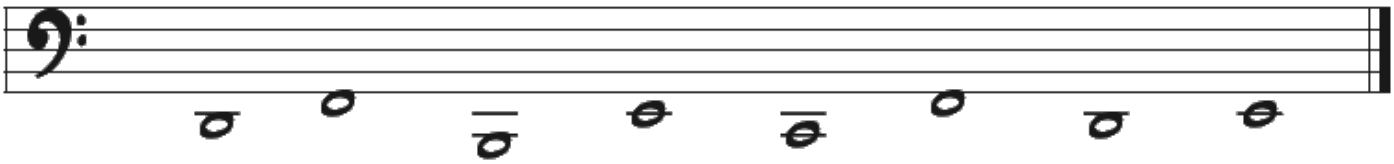

Name The notes below the staff in the bass clef

10)

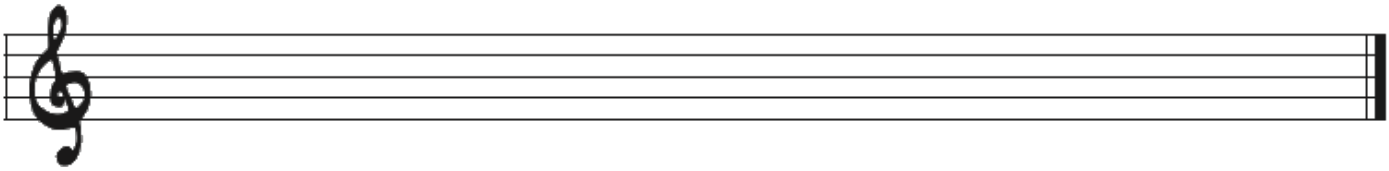

Write the ledger line note below the staff in the treble clef

C D A D G C A B

11)

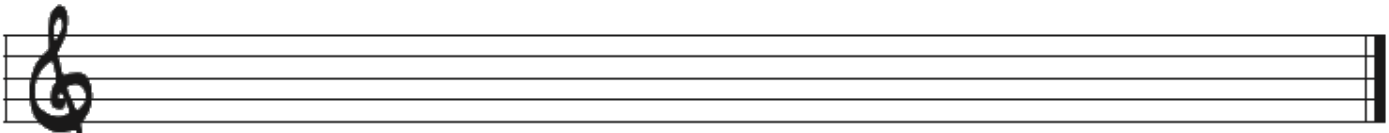

Write the ledger line note above the staff in the treble clef

C A D G B C G D

12)

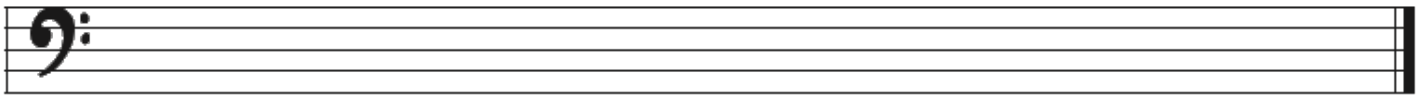

Write the ledger line note below the staff in the bass clef

C F D G E C F D

13)

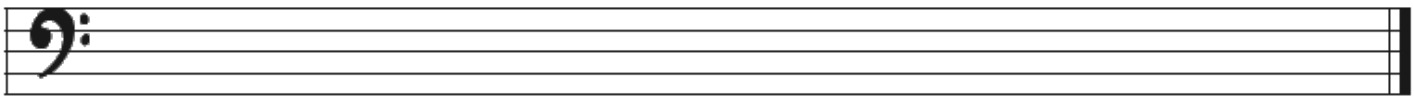

Write the ledger line note above the staff in the bass clef

F C E B D F C E